EARLY MATH

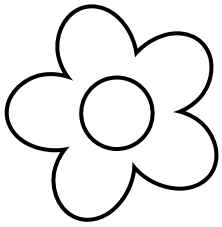
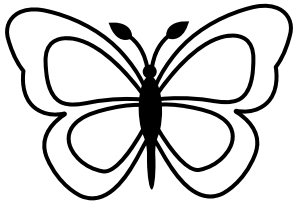
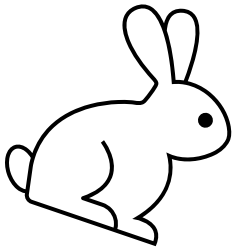

COLOR and COUNT

Math Practice

Counting Numbers 1-10

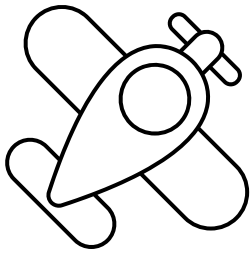
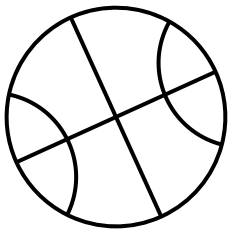
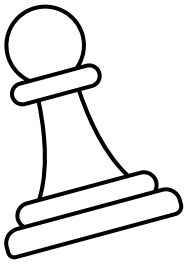

NAME _____ DATE _____

HOW MANY? Count the number of objects. Circle the correct number.

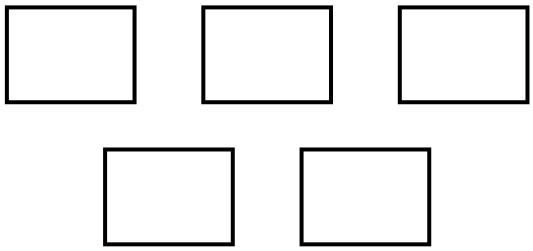	2 4 1 5
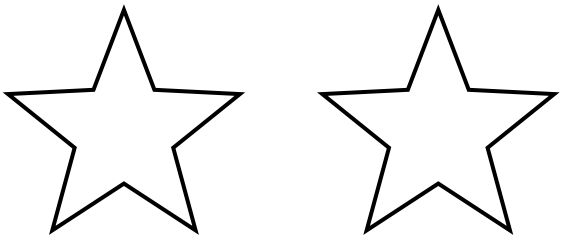	3 2 4 1
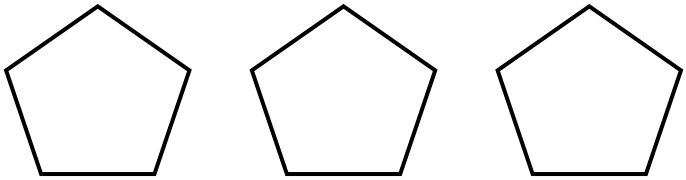	4 2 5 3
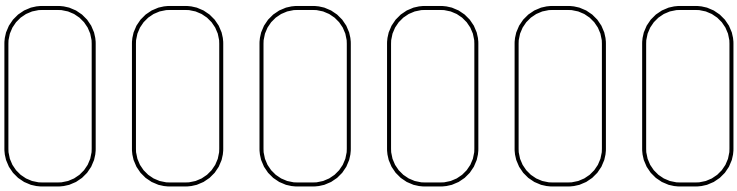	6 7 4 5
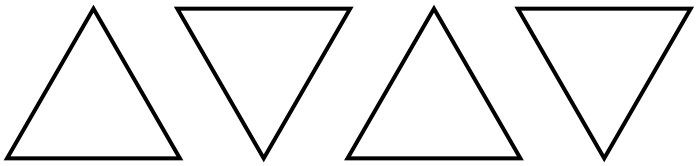	2 4 6 1

HOW MANY? Count the number of objects. Circle the correct number.

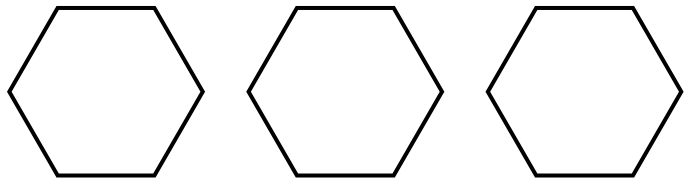	3 5 2 1
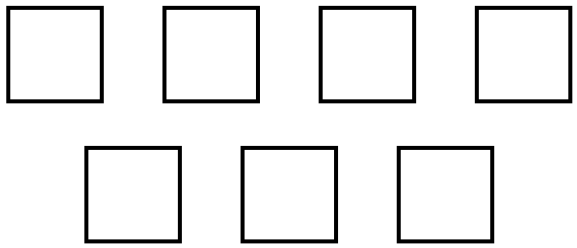	6 8 5 7
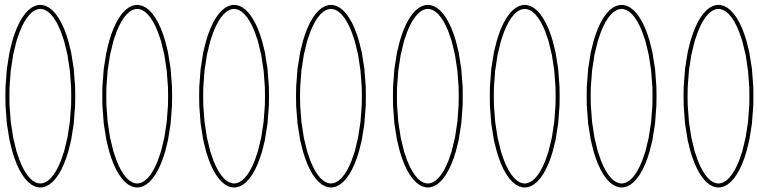	7 10 8 9
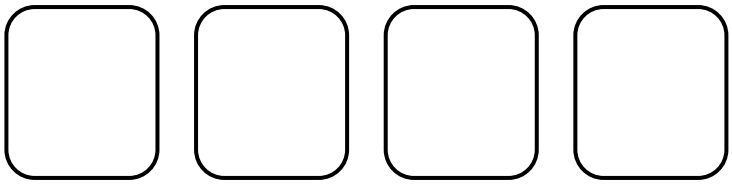	5 6 3 4
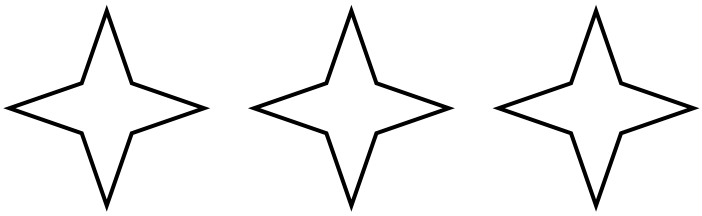	2 5 3 4

HOW MANY? Count the number of objects. Circle the correct number.

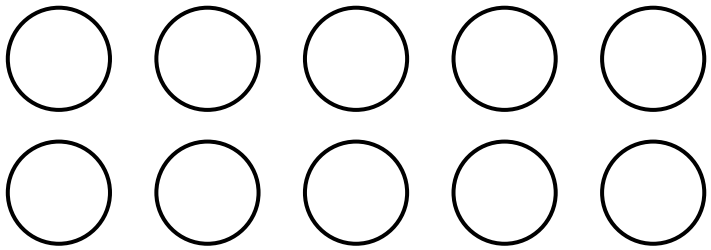	8 9 10 7
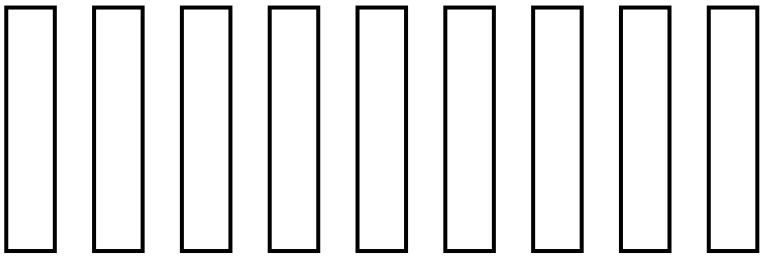	9 6 7 8
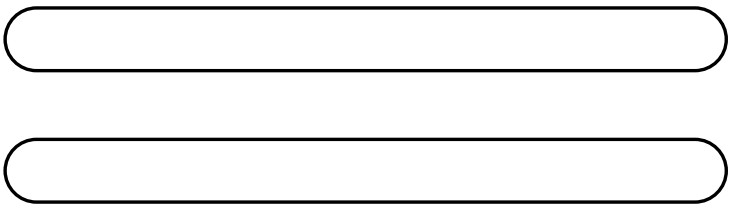	4 3 2 1
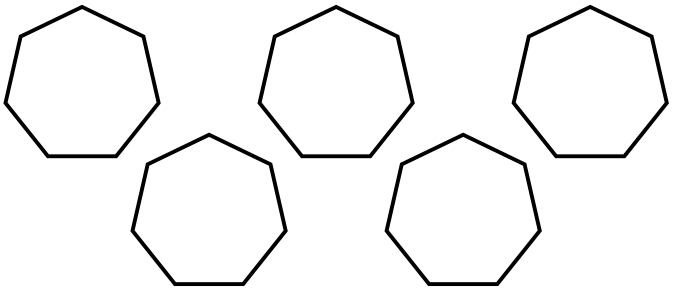	4 6 3 5
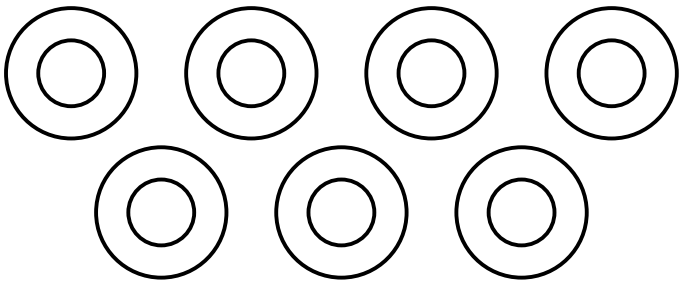	7 8 6 9

HOW MANY? Count the number of objects. Circle the correct number.

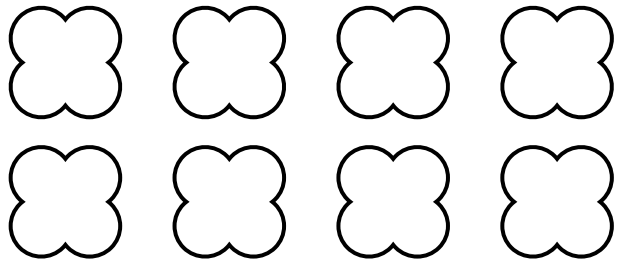	9 10 8 7
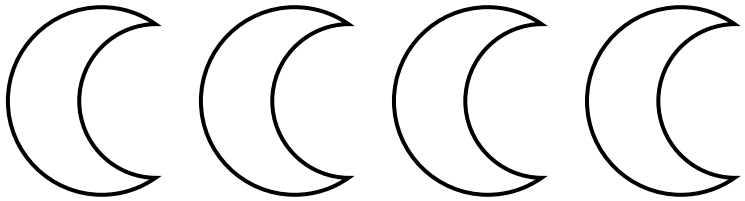	3 7 5 4
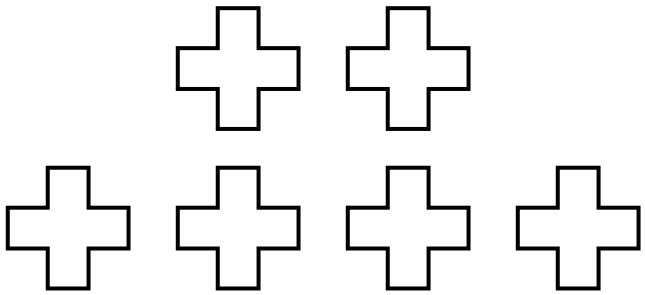	6 7 5 8
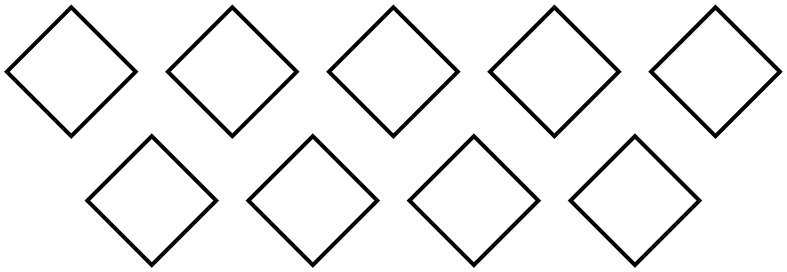	7 9 10 8
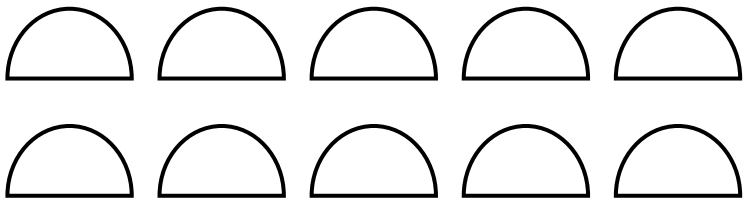	8 7 9 10

HOW MANY? Count the number of objects. Circle the correct number.

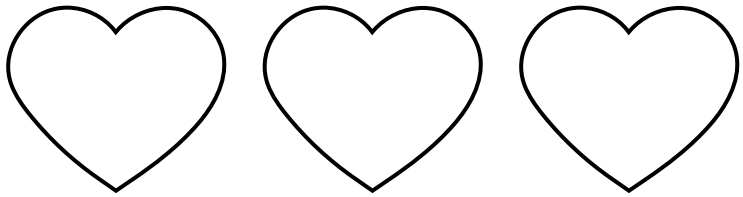	3 4 2 1
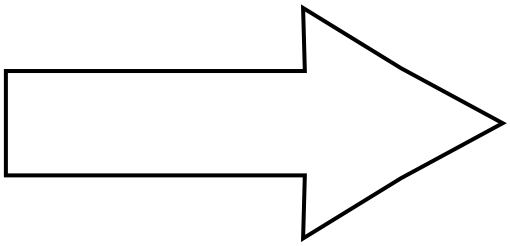	2 1 3 4
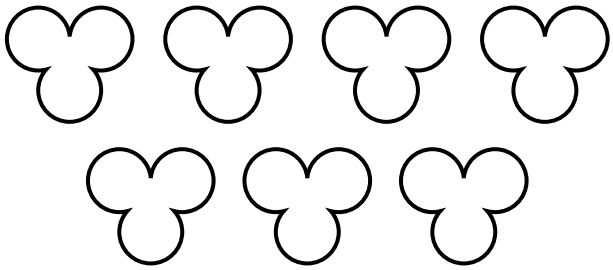	4 5 8 7
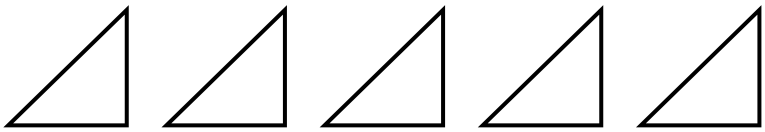	5 4 6 7
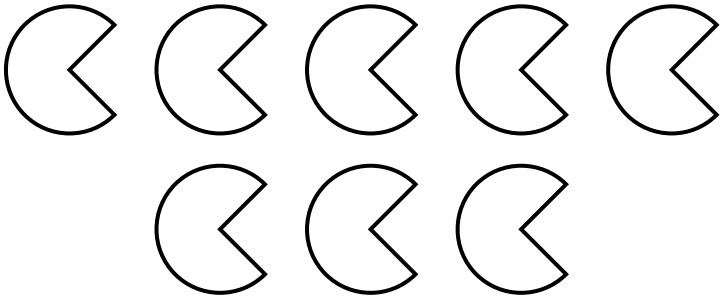	6 10 8 9

HOW MANY? Count the number of objects. Circle the correct number.

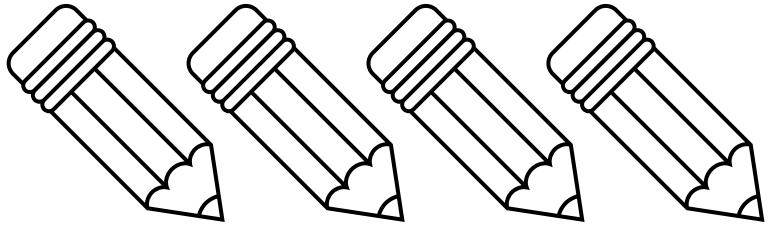	5 3 4 2
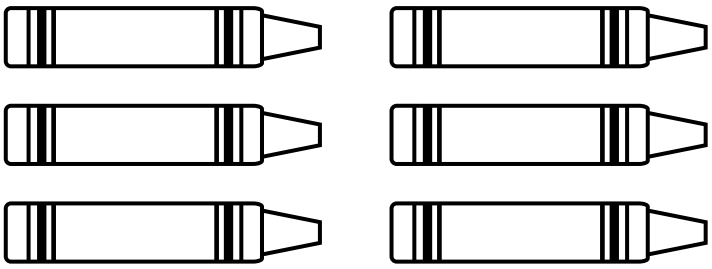	5 4 7 6
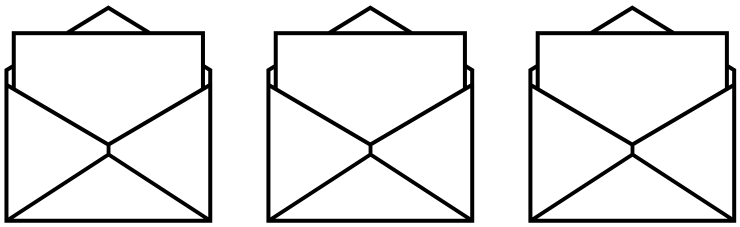	3 2 4 5
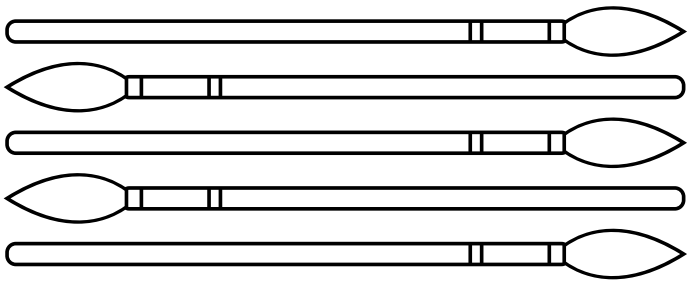	6 3 4 5
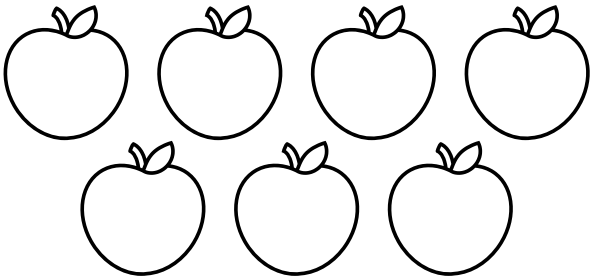	7 6 5 8

HOW MANY? Count the number of objects. Circle the correct number.

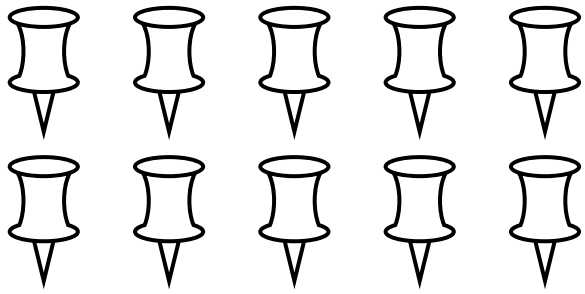	9 8 10 7
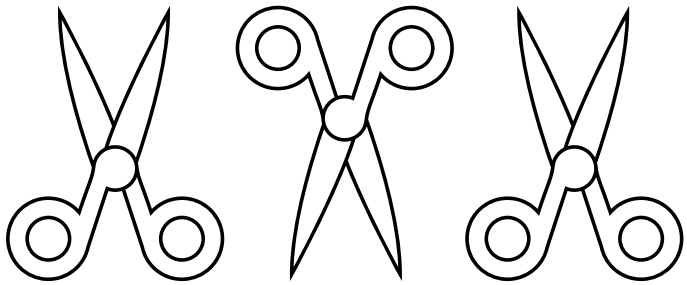	1 2 4 3
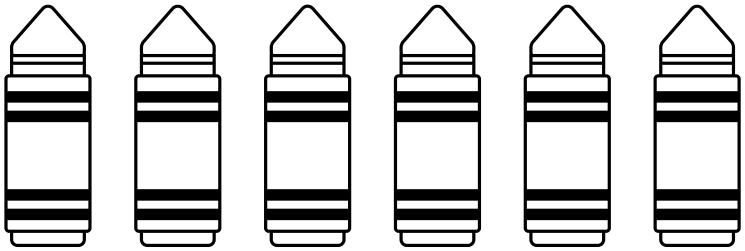	6 7 8 5
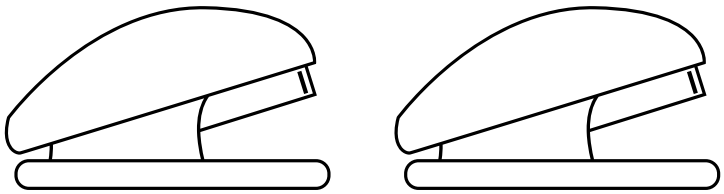	3 1 2 4
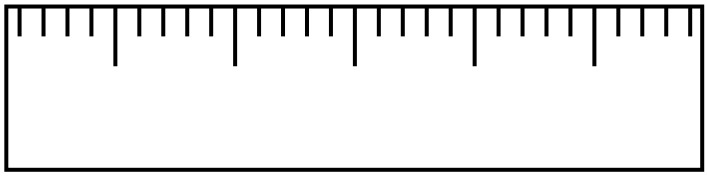	2 1 3 4

HOW MANY? Count the number of objects. Circle the correct number.

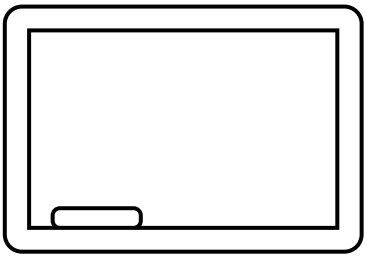	3 4 2 1
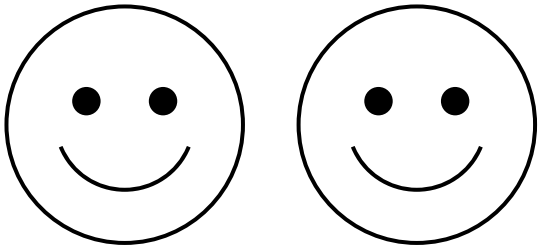	3 1 2 4
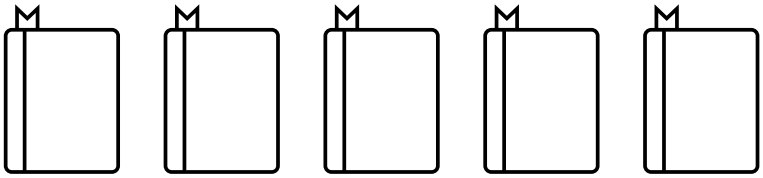	4 5 8 7
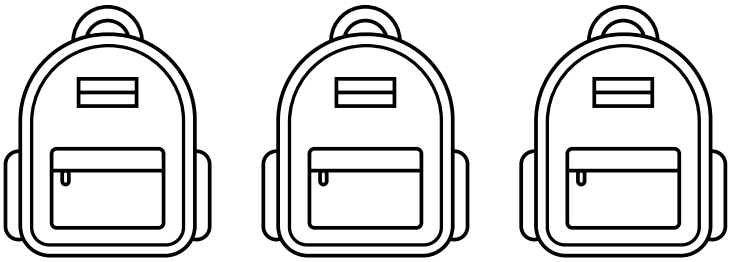	2 4 5 3
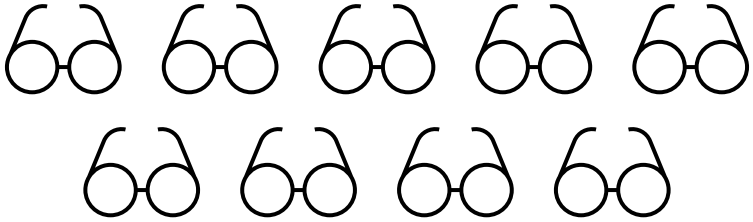	6 10 8 9

HOW MANY? Count the number of objects. Circle the correct number.

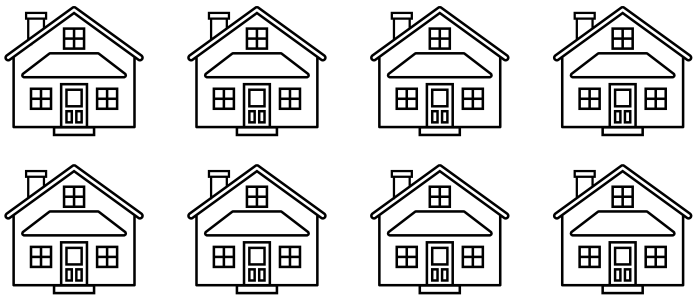	8 10 9 7
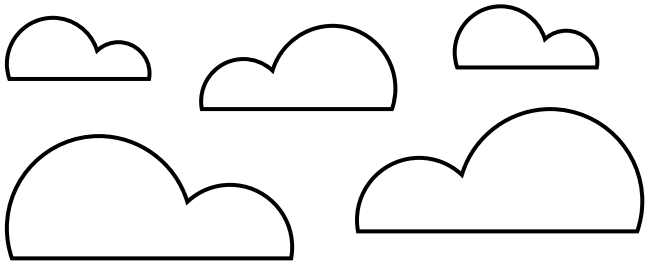	4 5 6 7
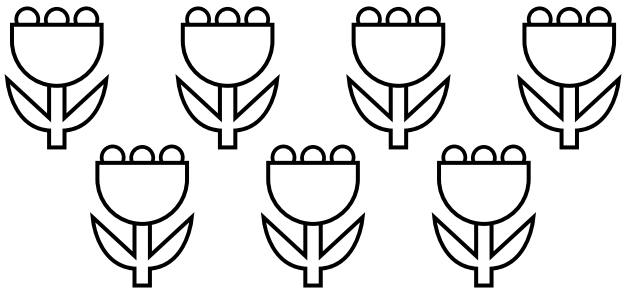	6 8 7 5
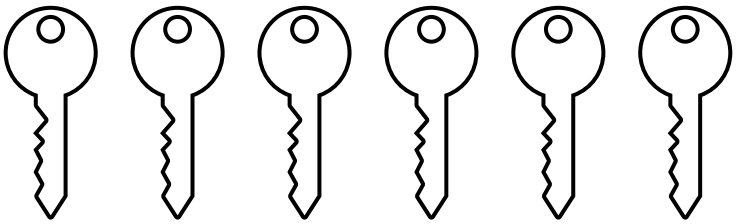	4 5 6 7
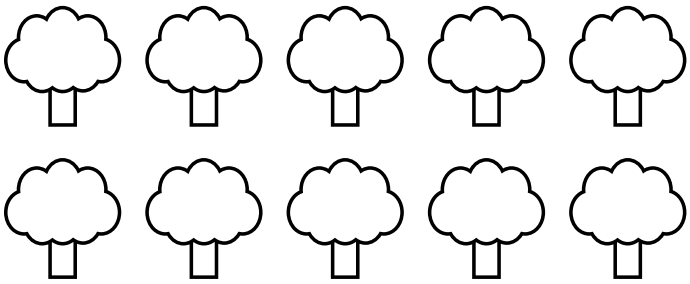	7 8 10 9

HOW MANY? Count the number of objects. Circle the correct number.

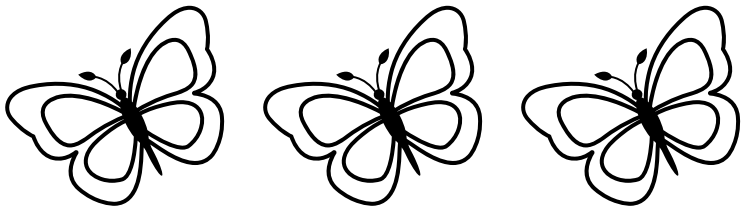	1 4 2 3
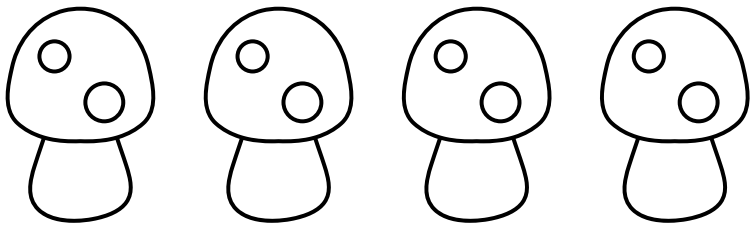	4 2 5 3
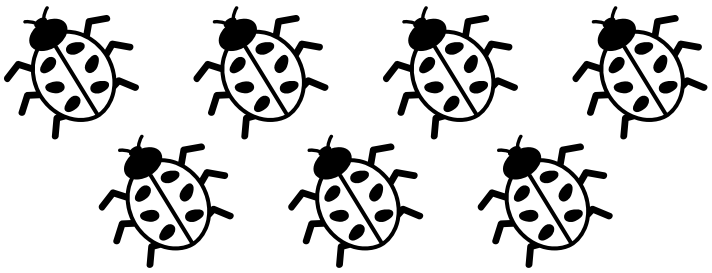	7 8 6 5
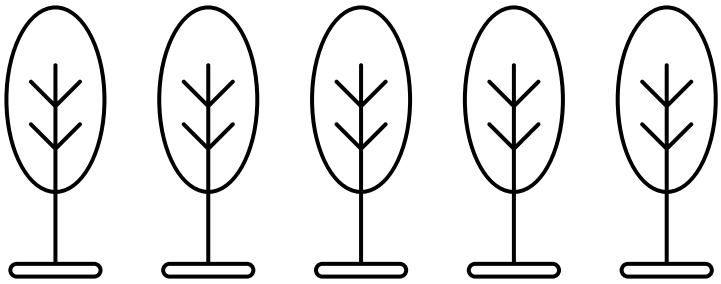	4 5 7 6
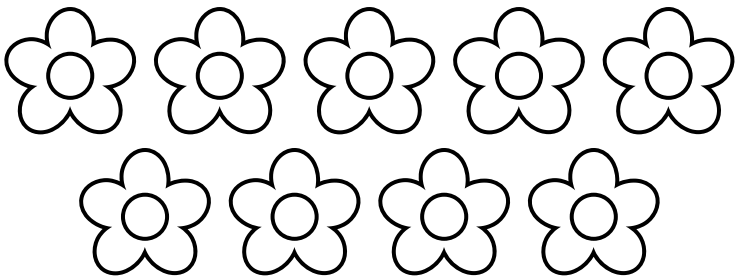	10 9 7 8

HOW MANY? Count the number of objects. Circle the correct number.

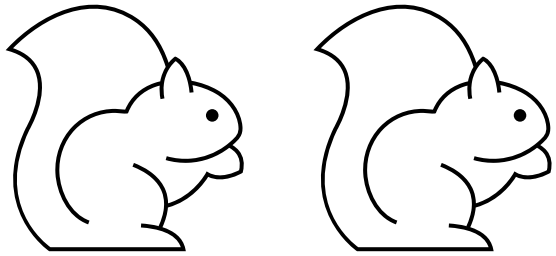	2 1 4 3
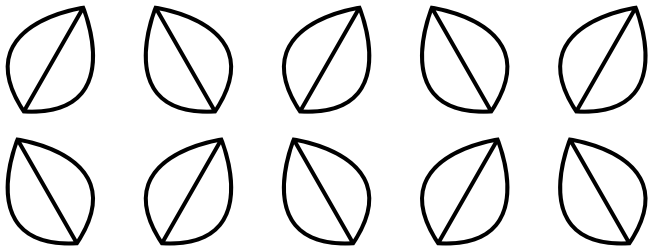	9 10 8 7
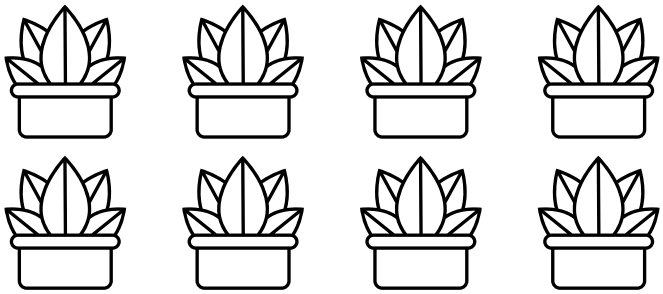	9 6 7 8
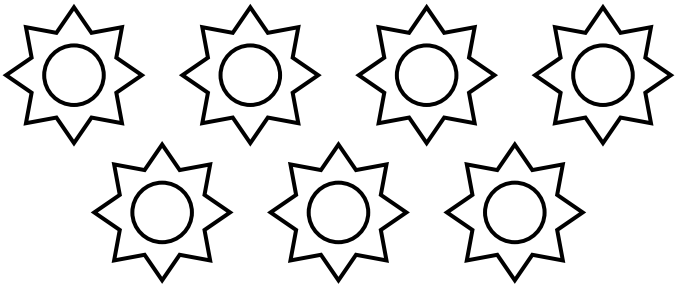	8 9 7 6
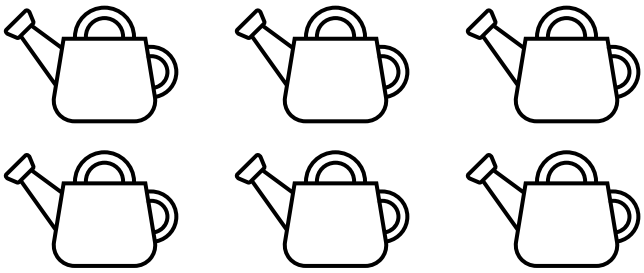	6 7 8 9

HOW MANY? Count the number of objects. Circle the correct number.

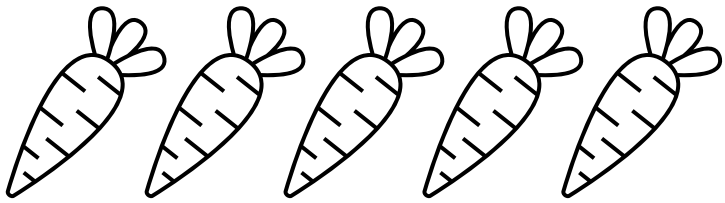	7 6 4 5
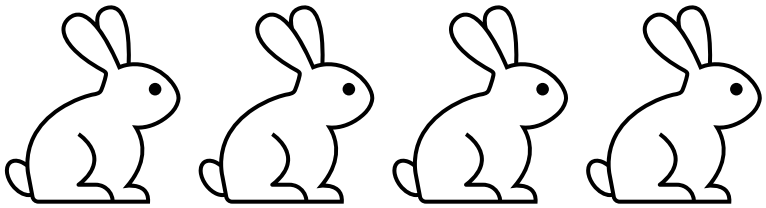	2 4 3 5
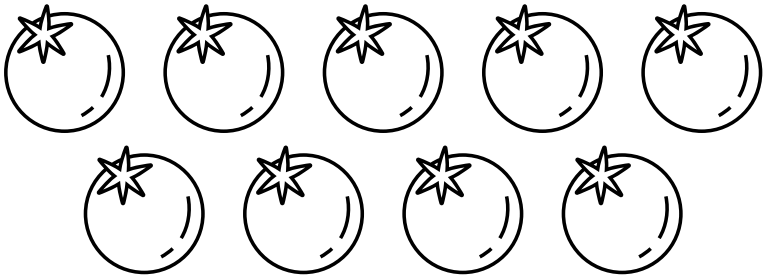	8 7 9 6
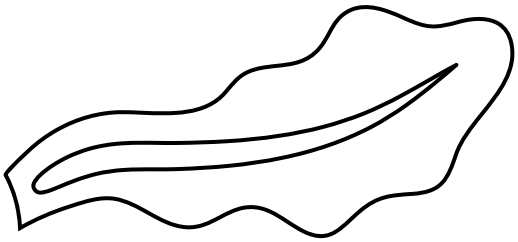	2 4 1 3
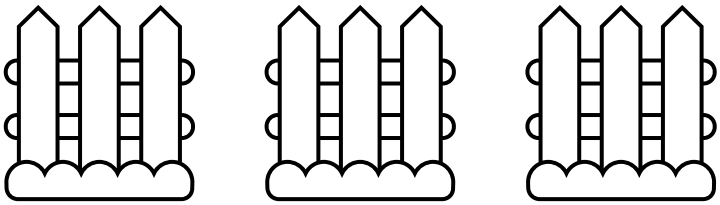	2 4 3 1

HOW MANY? Count the number of objects. Circle the correct number.

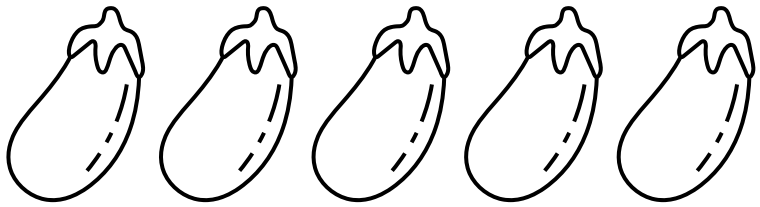	4 3 5 6
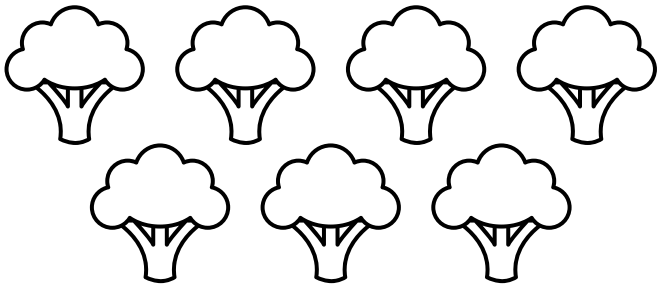	7 4 5 6
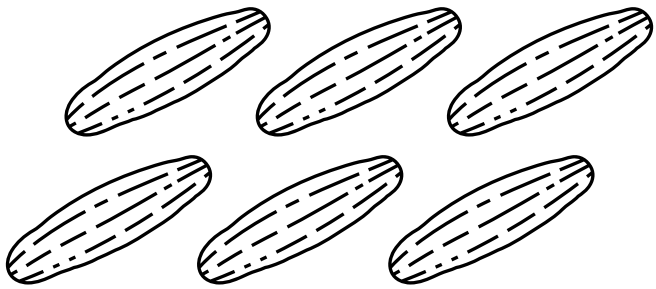	6 7 5 4
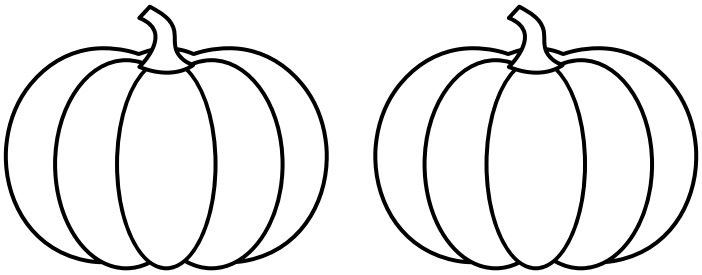	1 2 3 4
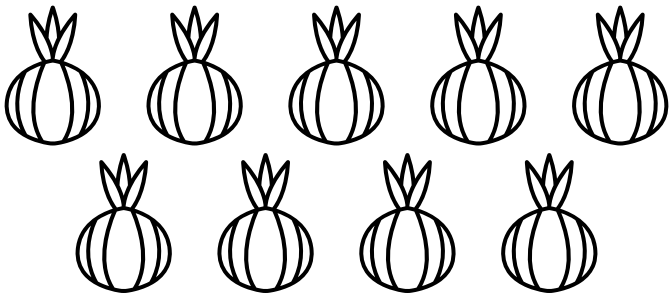	9 10 8 7

HOW MANY? Count the number of objects. Circle the correct number.

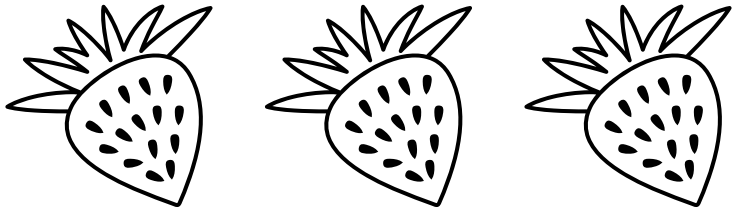	3 4 2 1
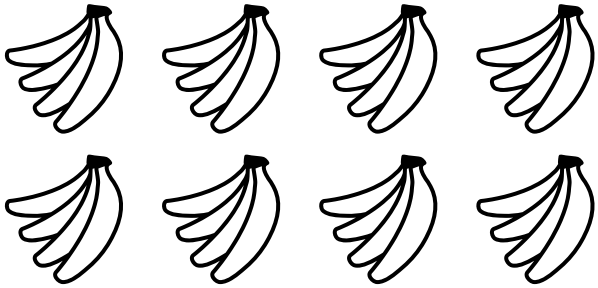	9 8 7 6
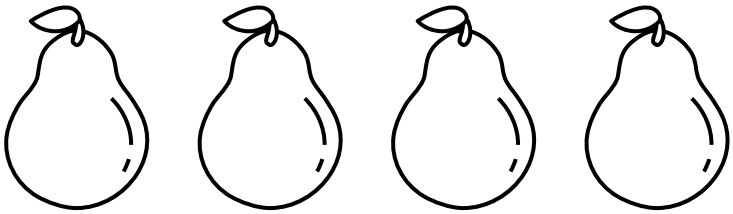	5 4 7 6
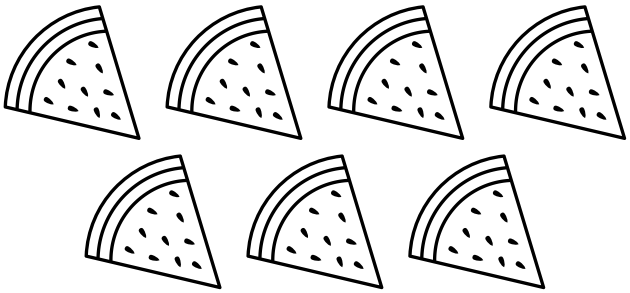	6 4 7 5
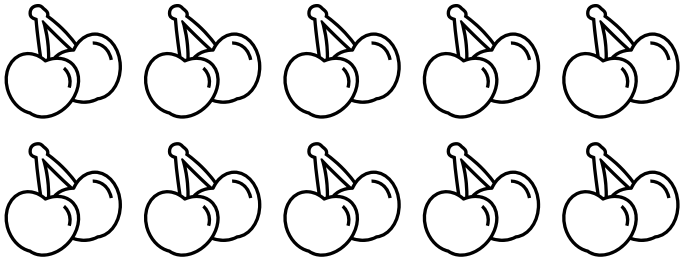	10 6 9 8

HOW MANY? Count the number of objects. Circle the correct number.

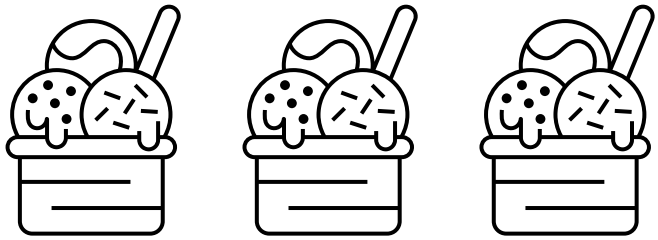	2 4 3 1
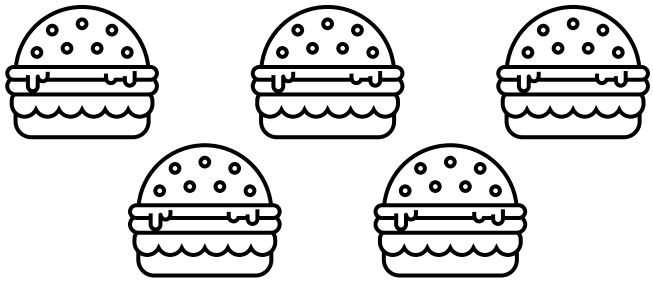	6 5 4 4
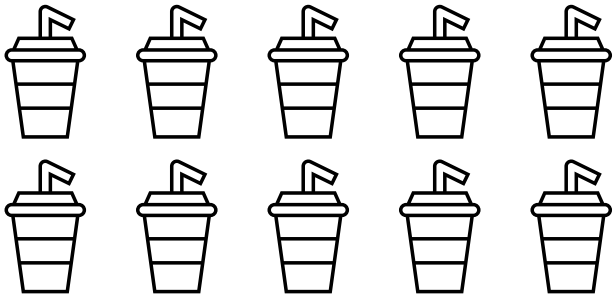	8 10 9 7
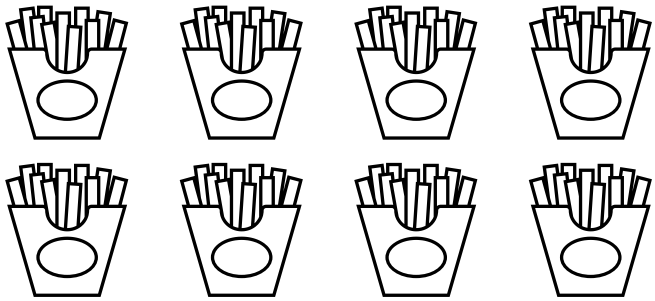	8 7 9 6
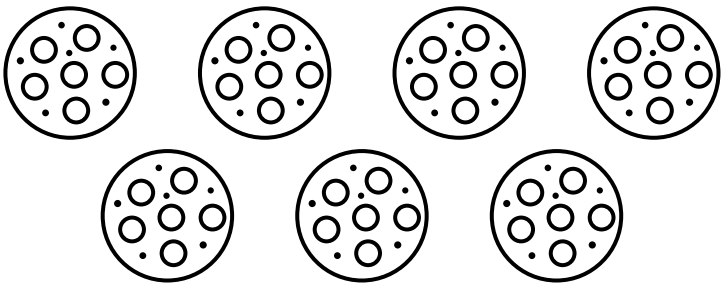	8 10 7 9

HOW MANY? Count the number of objects. Circle the correct number.

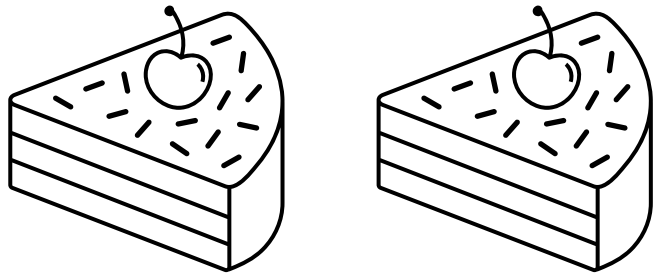	2 3 4 1
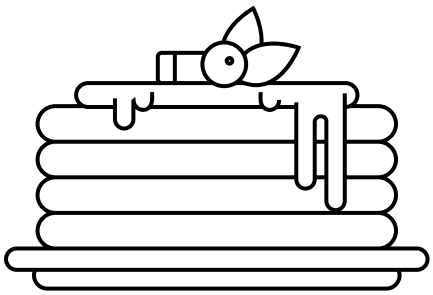	2 1 3 4
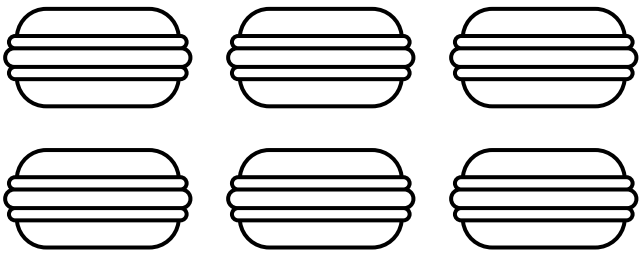	6 5 8 7
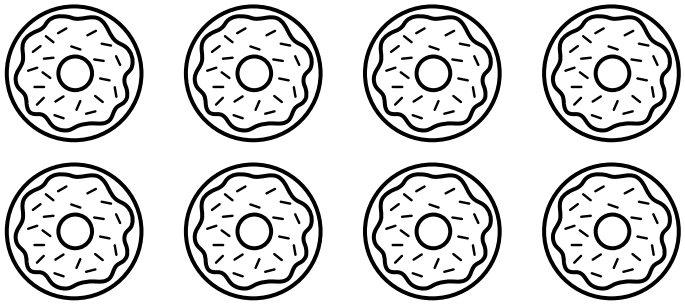	8 9 6 7
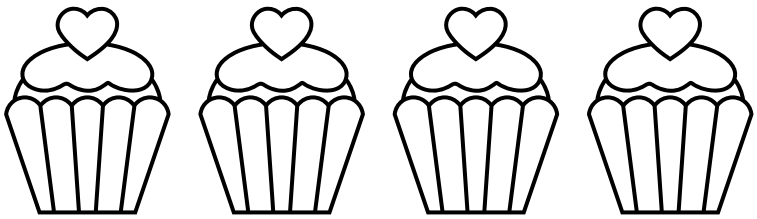	3 4 5 6

HOW MANY? Count the number of objects. Circle the correct number.

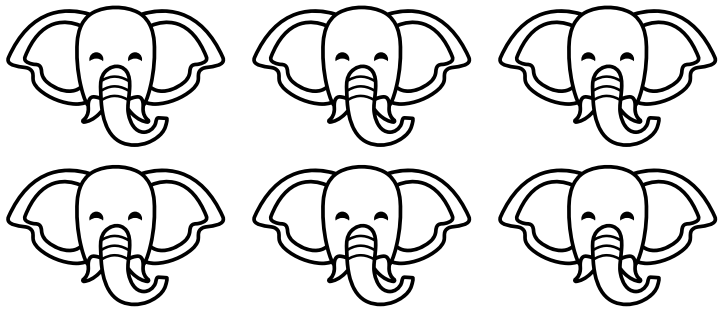	7 4 5 6
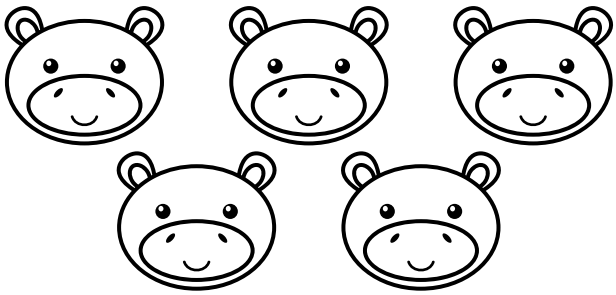	6 4 5 3
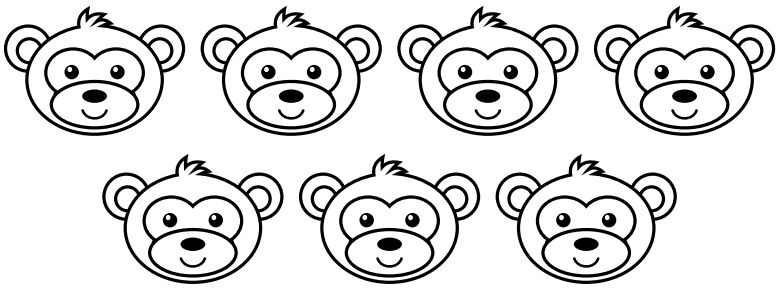	7 8 10 9
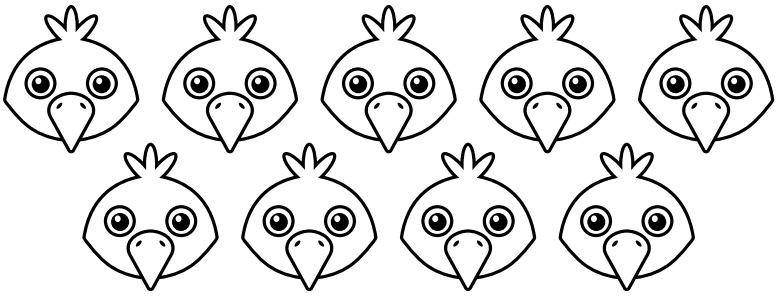	8 9 7 10
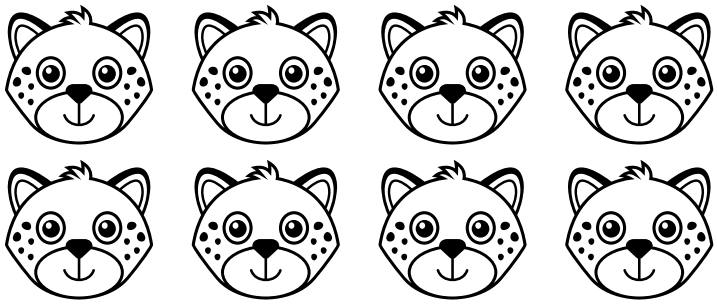	6 7 9 8

HOW MANY? Count the number of objects. Circle the correct number.

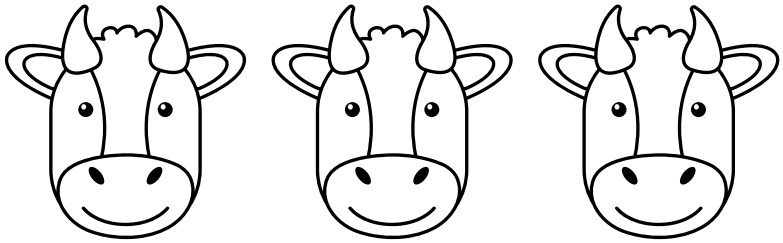	2 4 3 1
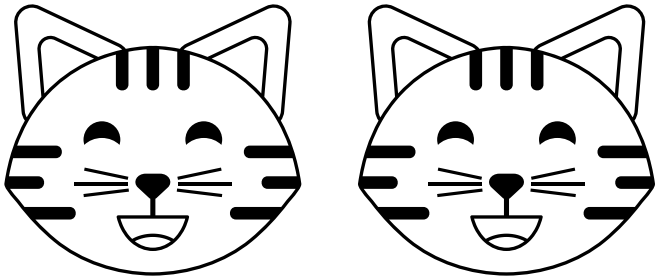	1 2 3 4
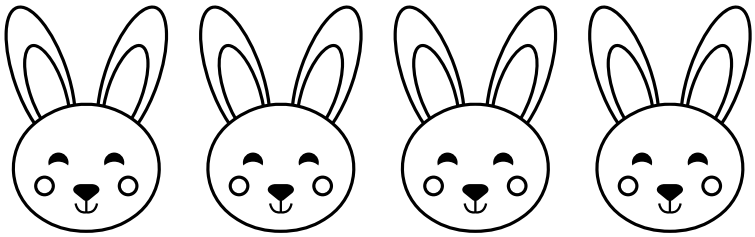	5 4 6 3
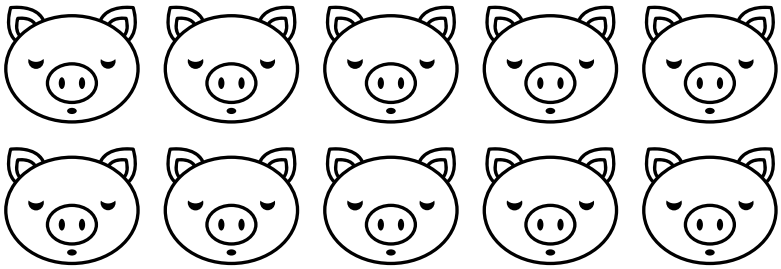	10 9 8 7
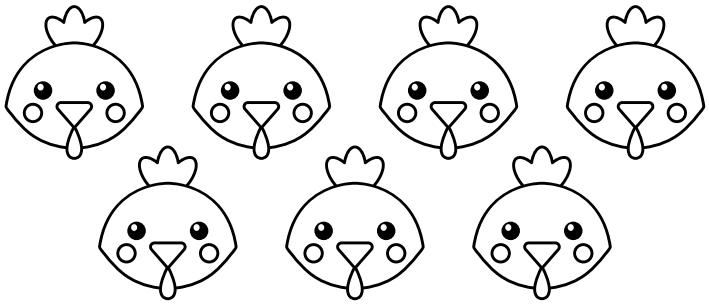	8 6 7 9

HOW MANY? Count the number of objects. Circle the correct number.

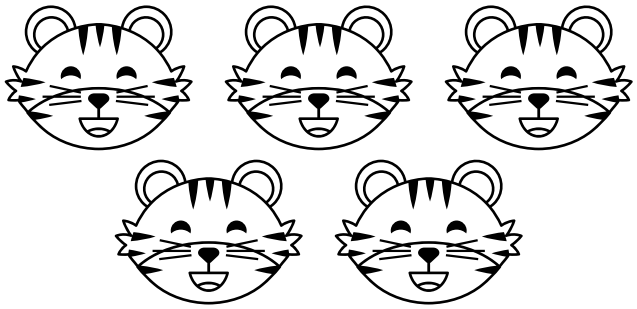	5 4 6 3
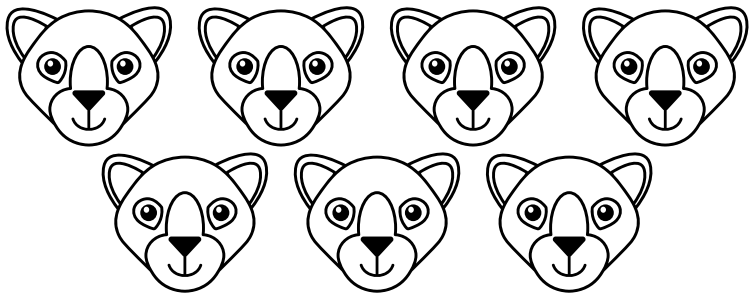	7 9 8 6
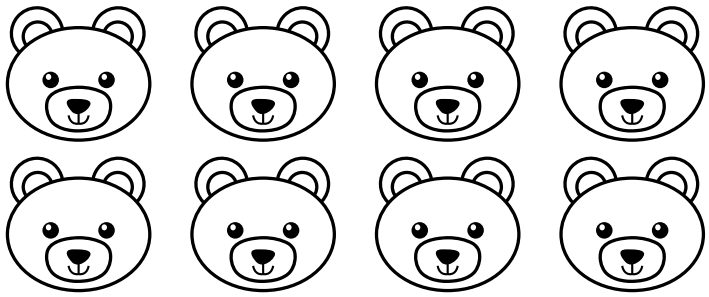	8 7 10 9
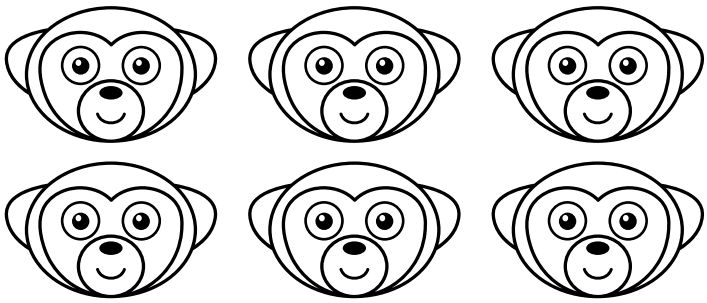	6 5 8 7
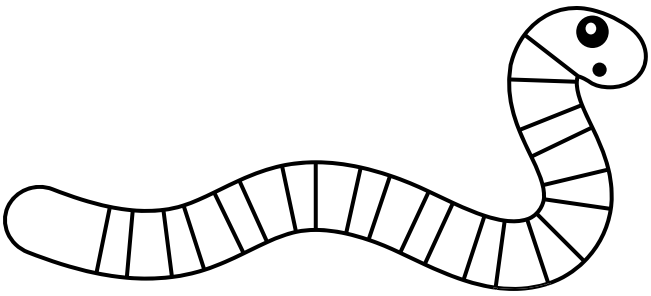	2 1 3 4

HOW MANY? Count the number of objects. Circle the correct number.

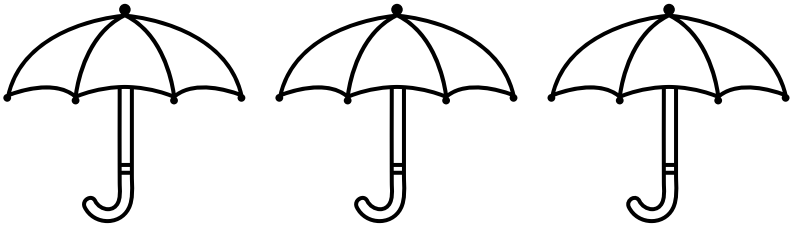	1 3 2 4
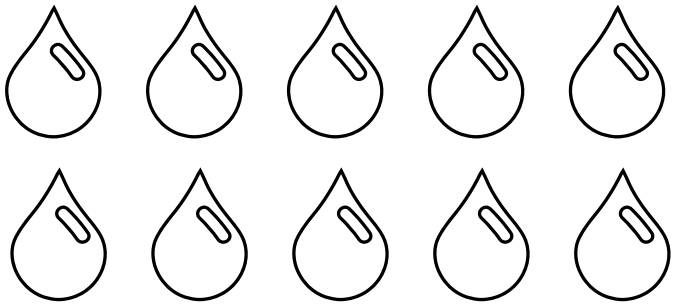	10 9 8 7
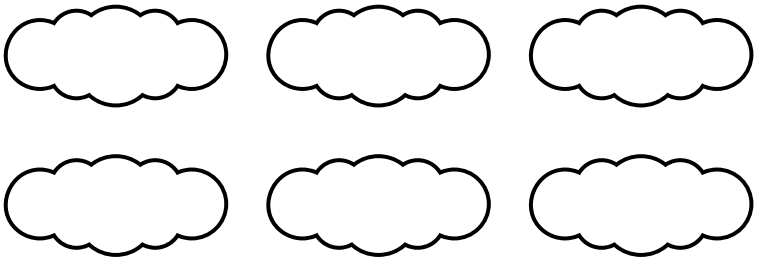	4 5 7 6
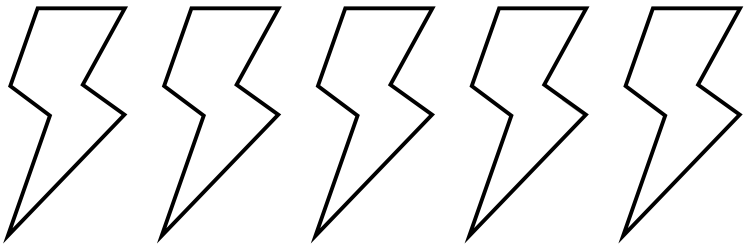	4 5 6 7
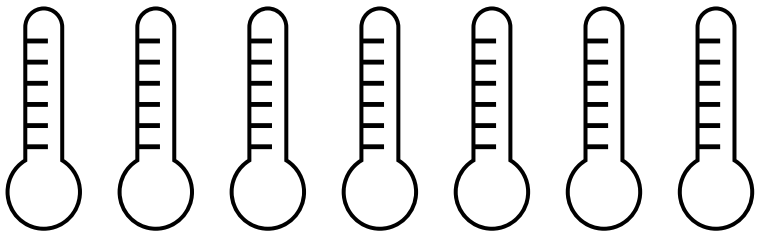	7 8 10 9

HOW MANY? Count the number of objects. Circle the correct number.

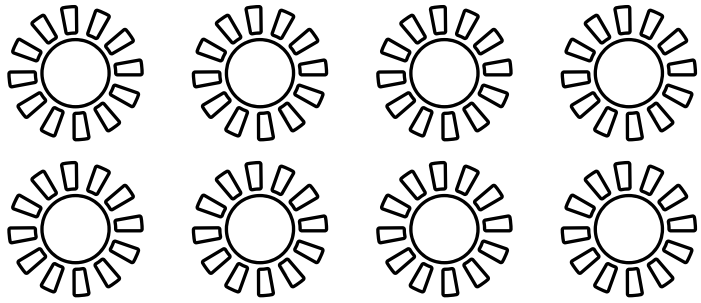	8 9 6 10
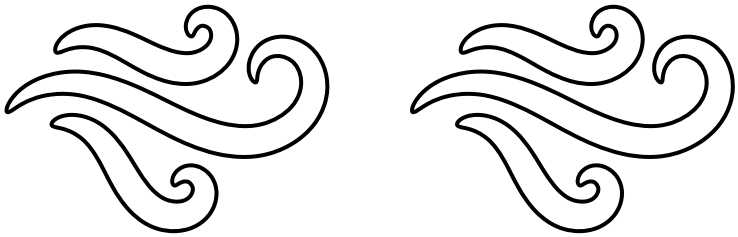	3 1 2 4
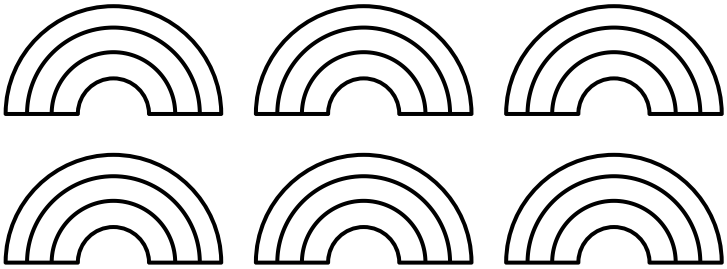	6 7 8 5
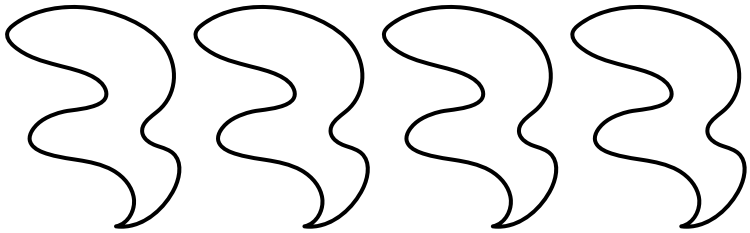	5 4 7 6
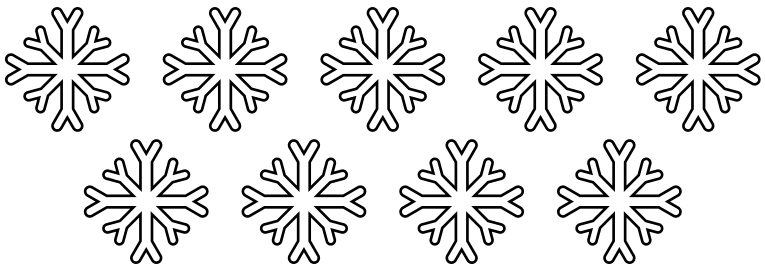	9 10 8 7

HOW MANY? Count the number of objects. Circle the correct number.

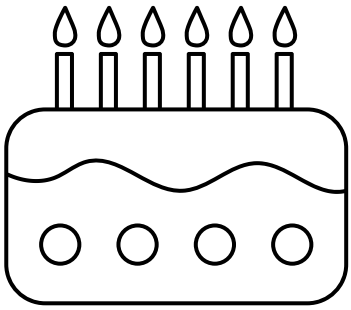	3 4 2 1
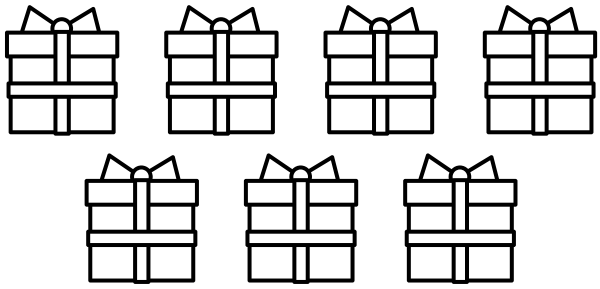	6 8 7 9
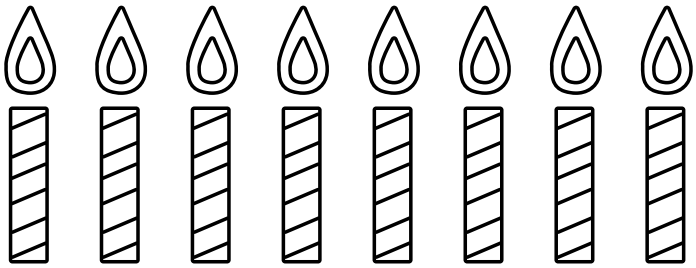	9 5 8 7
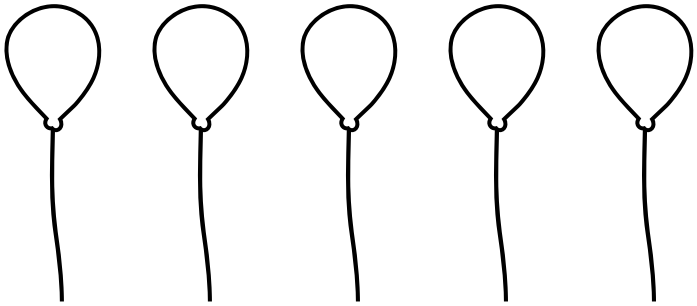	5 4 6 7
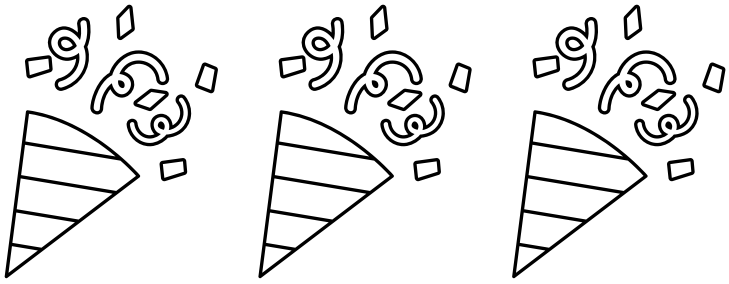	4 3 5 2

HOW MANY? Count the number of objects. Circle the correct number.

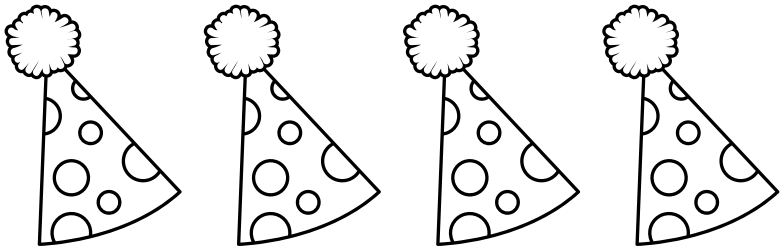	3 4 2 5
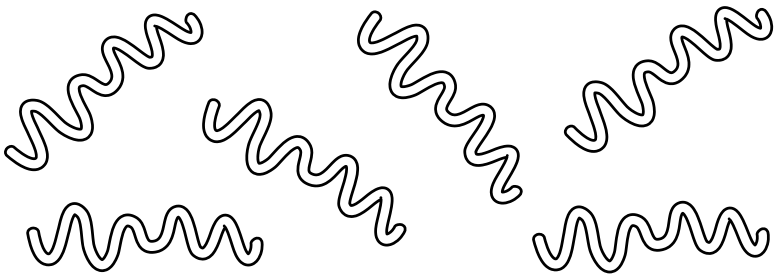	5 7 6 8
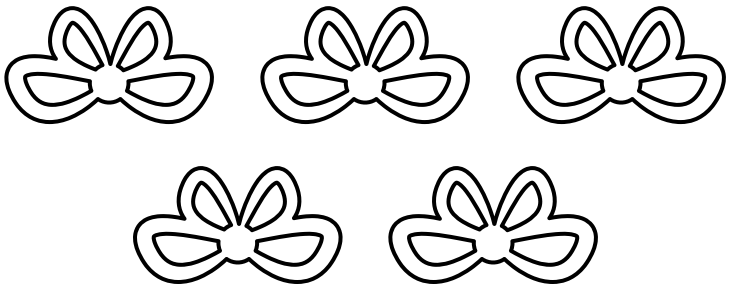	4 5 6 7
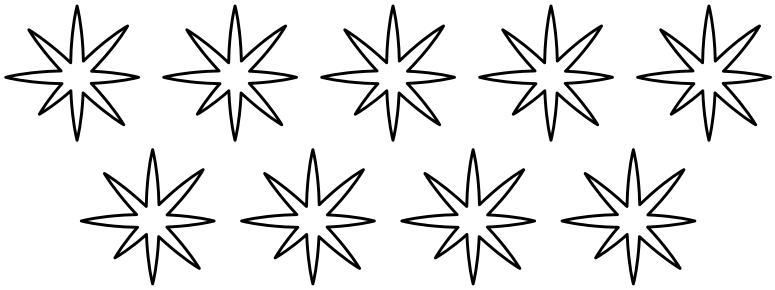	10 8 7 9
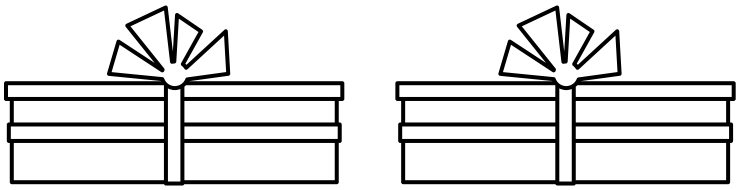	3 2 4 1

HOW MANY? Count the number of objects. Circle the correct number.

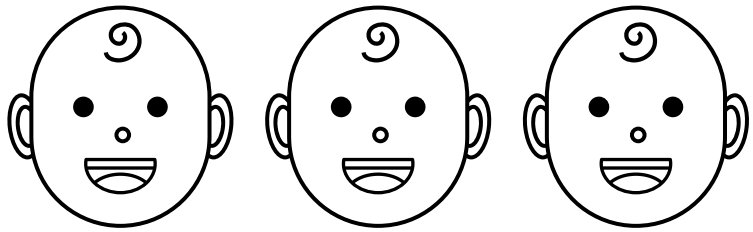	2 4 3 1
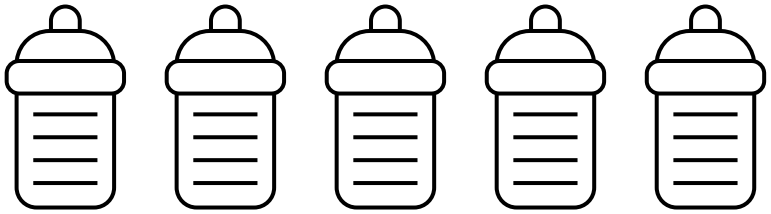	5 6 3 4
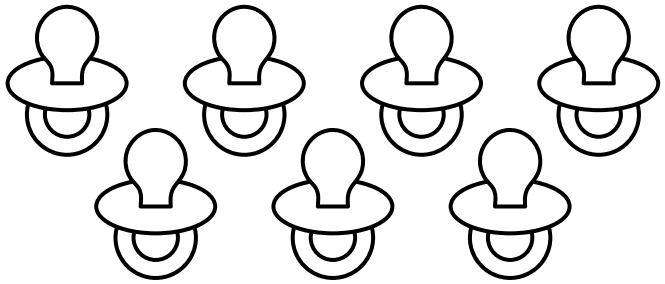	8 6 7 9
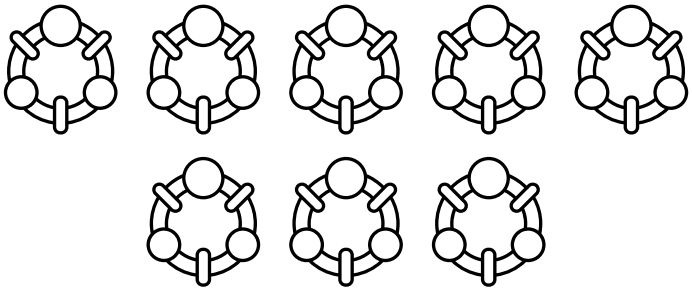	6 8 9 7
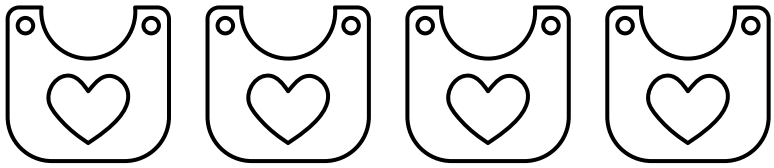	3 5 2 4

HOW MANY? Count the number of objects. Circle the correct number.

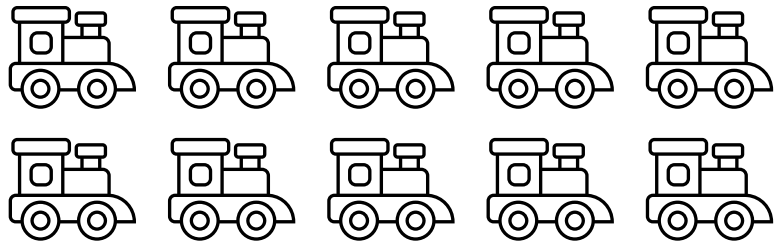	9 10 8 7
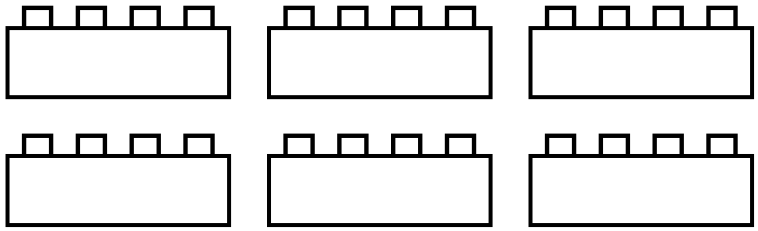	5 6 7 4
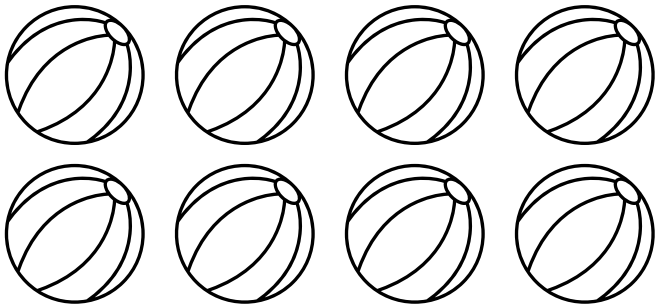	8 6 7 9
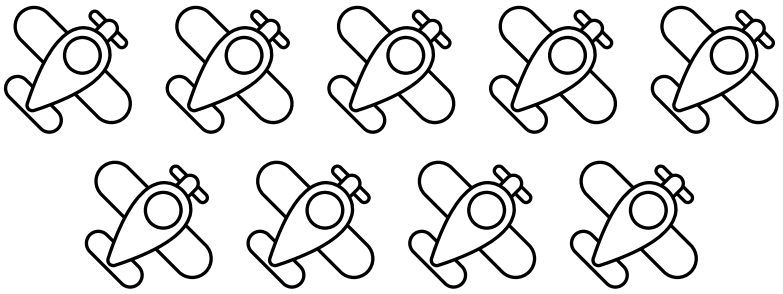	8 10 9 7
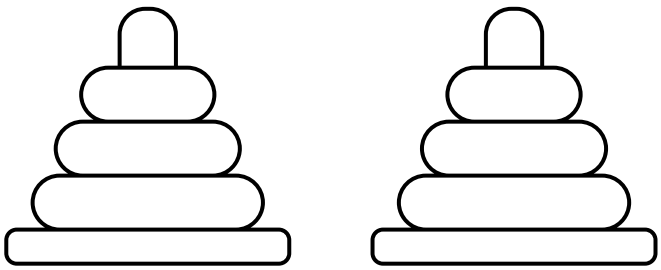	1 3 4 2

HOW MANY? Count the number of objects. Circle the correct number.

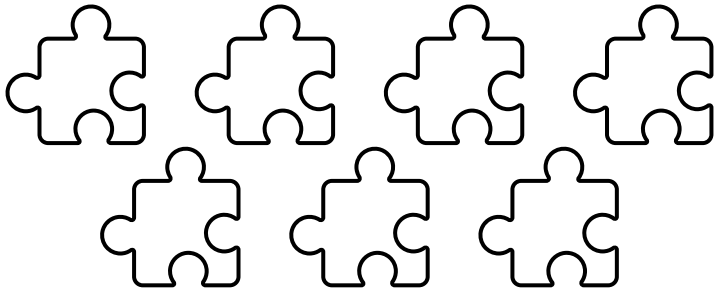	5 8 6 7
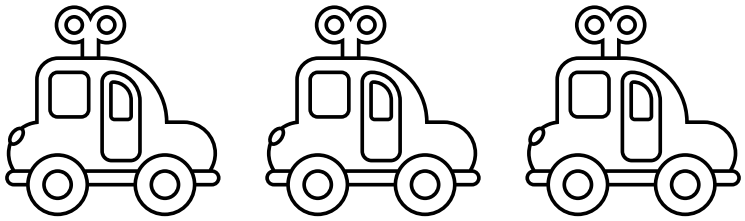	3 4 2 1
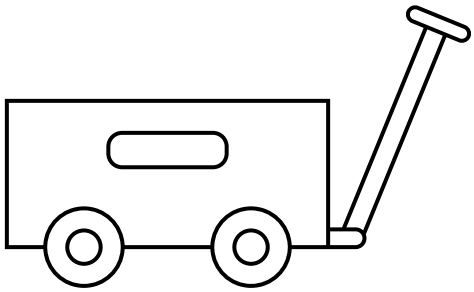	2 3 1 4
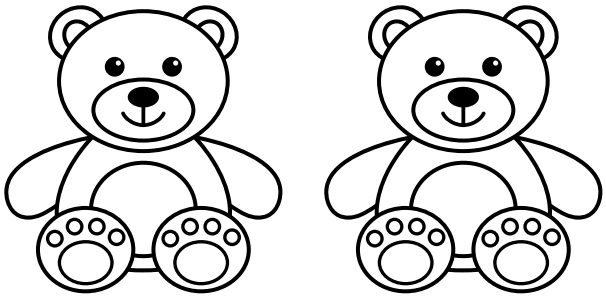	3 2 4 1
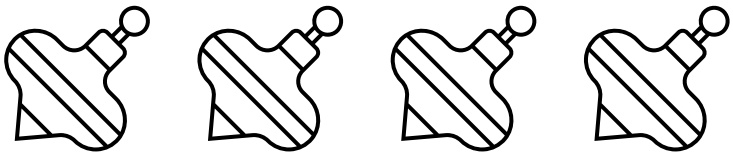	4 5 3 6

HOW MANY? Count the number of objects. Circle the correct number.

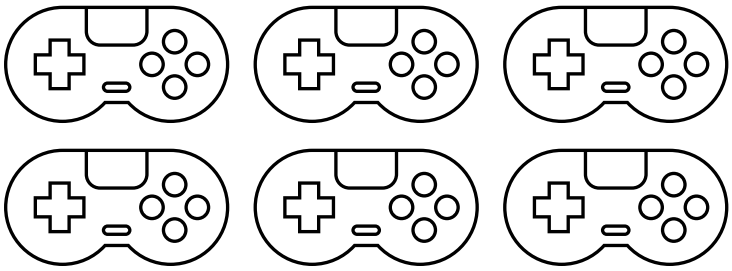	5 6 7 4
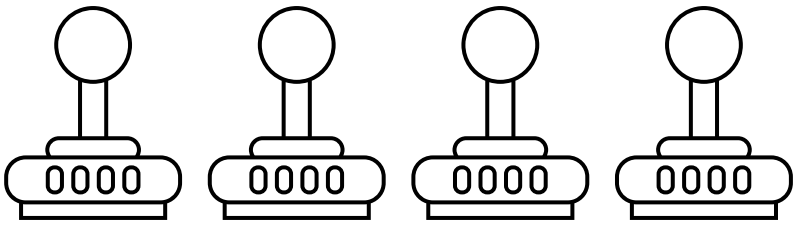	2 5 3 4
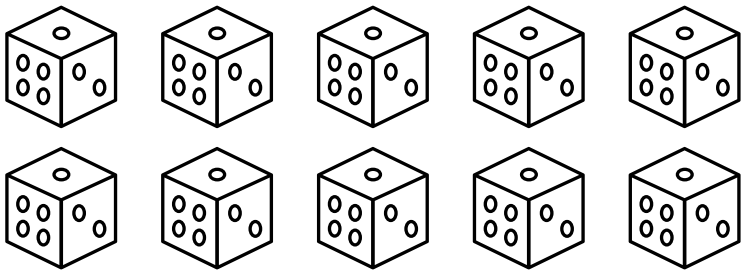	10 8 9 7
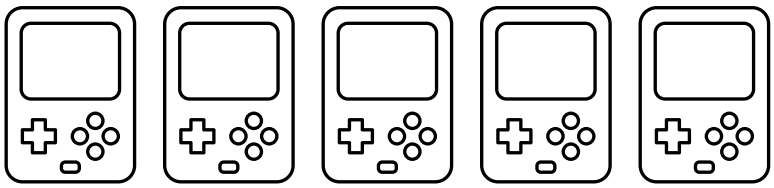	4 5 6 7
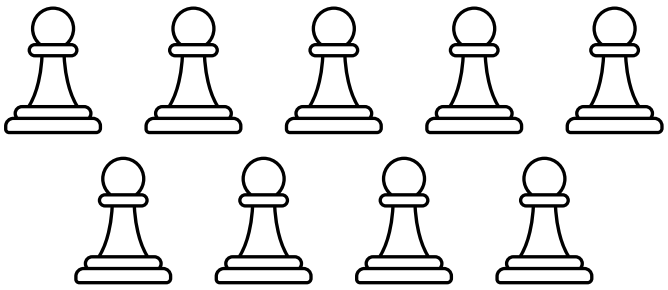	10 9 8 7

HOW MANY? Count the number of objects. Circle the correct number.

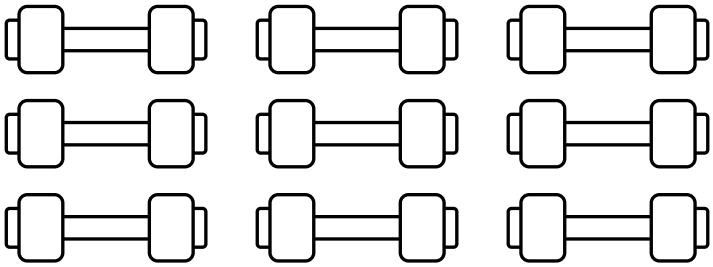	8 9 10 7
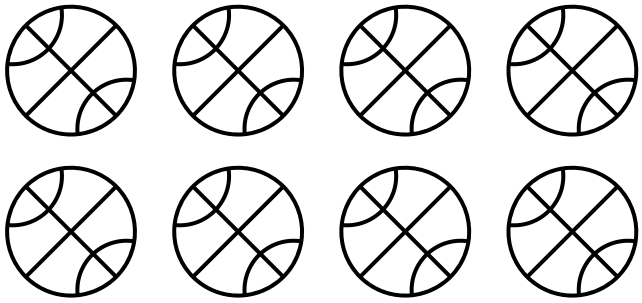	9 7 8 10
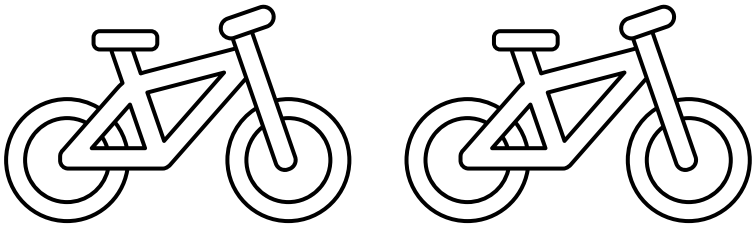	4 3 1 2
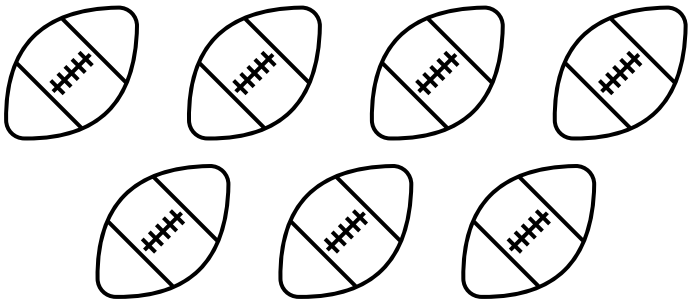	5 7 6 8
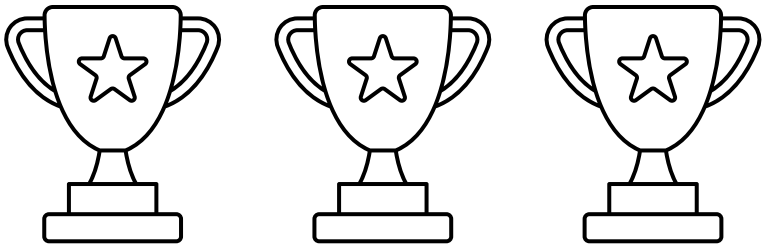	5 4 3 2

HOW MANY? Count the number of objects. Circle the correct number.

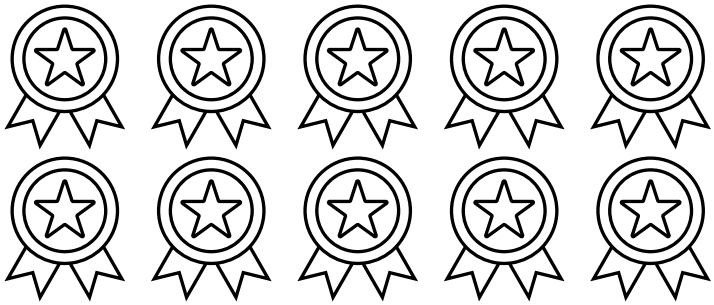	9 8 7 10
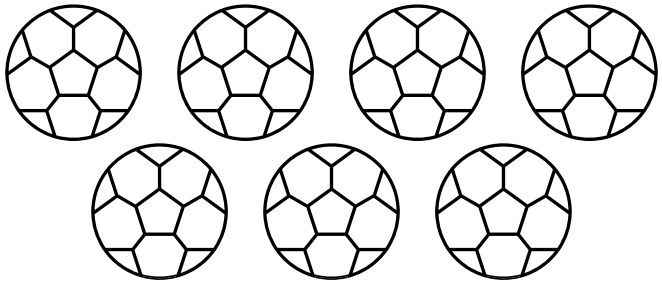	8 7 6 9
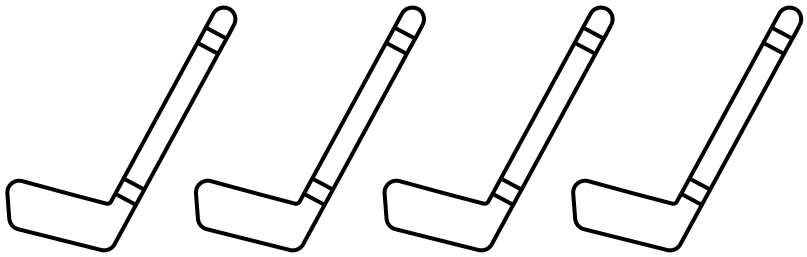	4 5 6 3
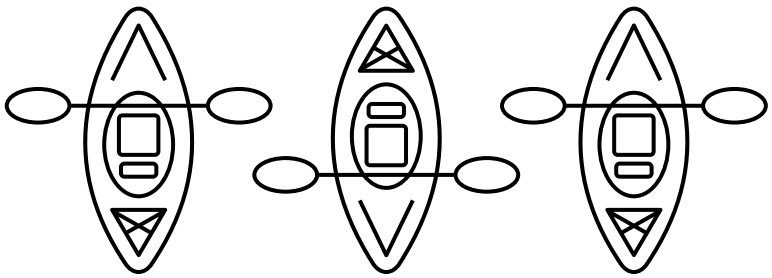	4 3 2 5
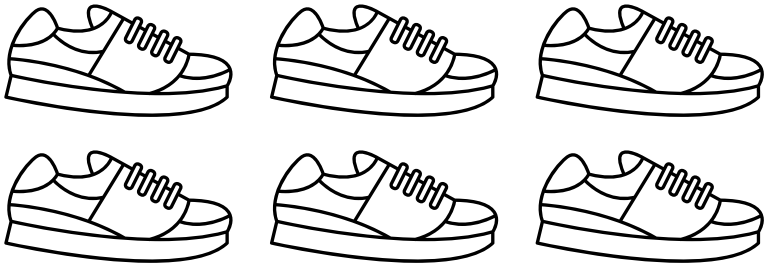	6 7 5 8

HOW MANY? Count the number of objects. Circle the correct number.

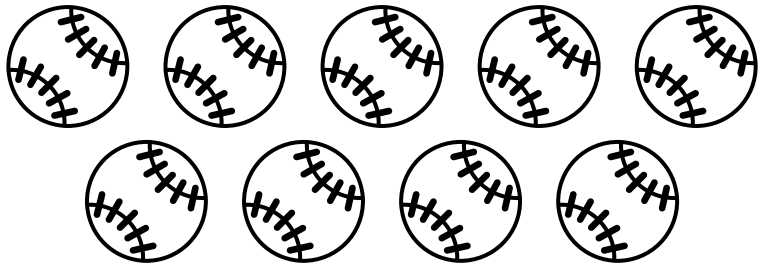	10 8 9 7
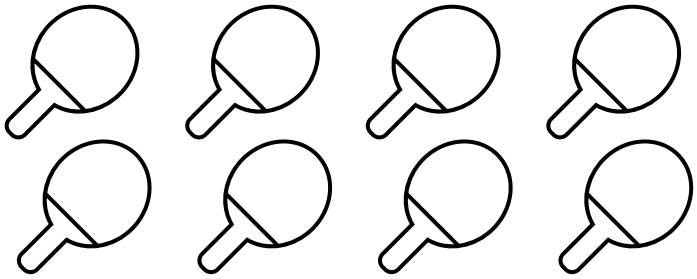	8 9 7 6
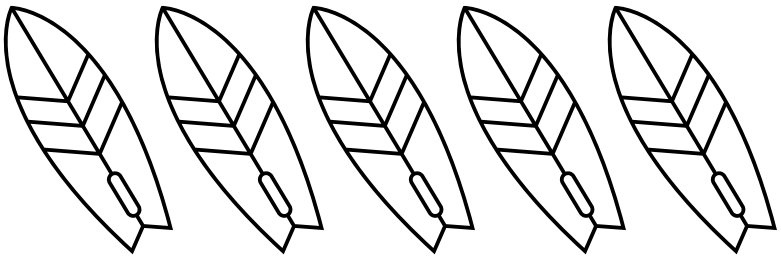	7 6 8 5
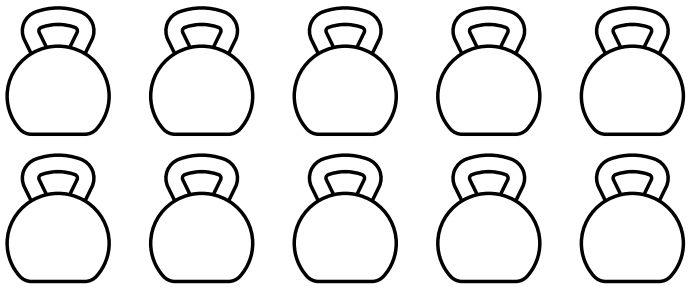	10 9 8 7
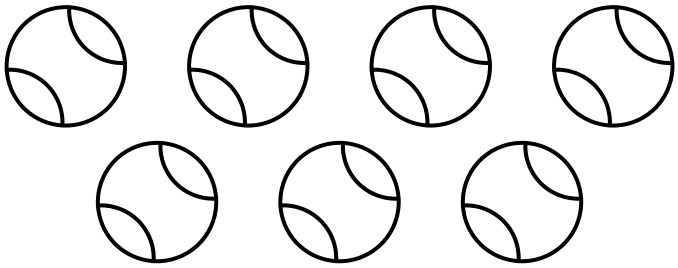	6 7 8 9